Name: Period: Date:

Practice Worksheet:
How do you use properties of parallelograms to solve problems?

Find the value of each variable in the parallelogram.

1.

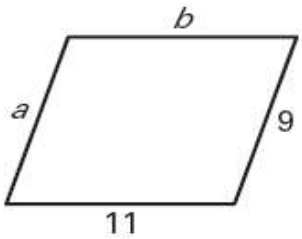

2.

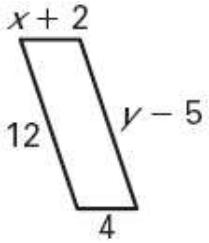

3.

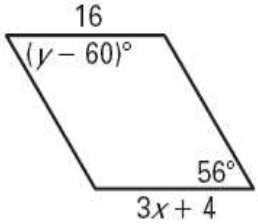

4.

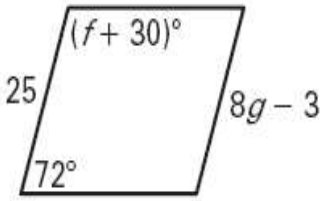

5.

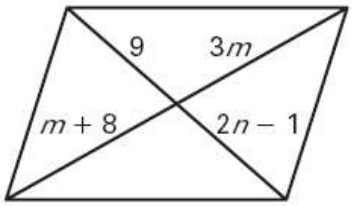

6.

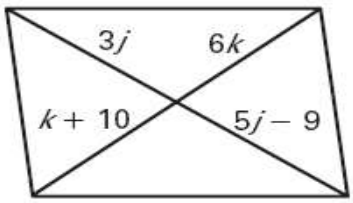